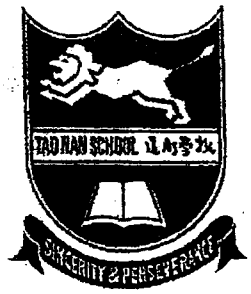

2023 PRIMARY 3 END-OF-YEAR EXAMINATION

Name : _____ ( )

Class : Primary 3 ( )

Date: 26 October 2023

Time: 8.00 a.m. - 9.15 a.m.

Duration: 1 hour 15 minutes

SCIENCE

BOOKLET A

INSTRUCTIONS TO CANDIDATES

1. Write your name, class and register number.
2. Do not turn over this page until you are told to do so.
3. Follow all instructions carefully.
4. Answer all questions.
5. Shade your answers on the Optical Answer Sheet (OAS) provided.

www.sgexams.com

www.sgexams.com

Booklet A (17 x 2 marks)

For each question from 1 to 17, four options are given. One of them is the correct answer. Make your choice (1, 2, 3 or 4) and shade your answer on the Optical Answer Sheet.

(34 marks)

---

1. The pictures below show some characteristics of living things. Which of the following shows that living things can respond to changes?

   (1) A hen lays eggs in a nest.

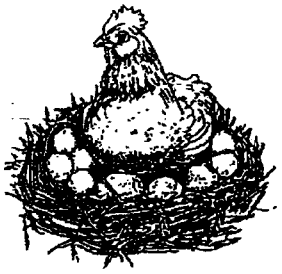

   (2) A baby becomes a boy over five years.

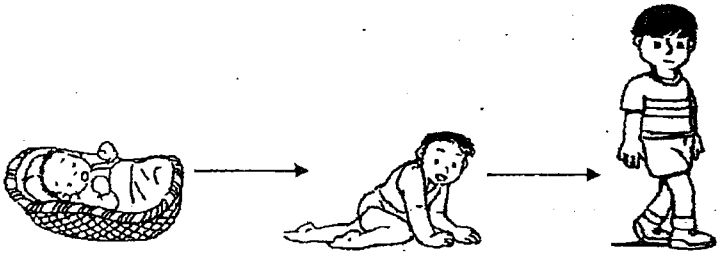

   (3) A bird feeds on the nectar of a flower.

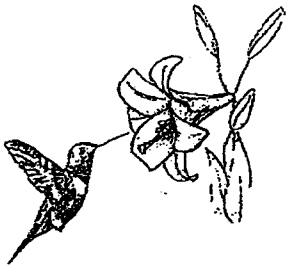

   (4) A tortoise hides in its shell when touched.

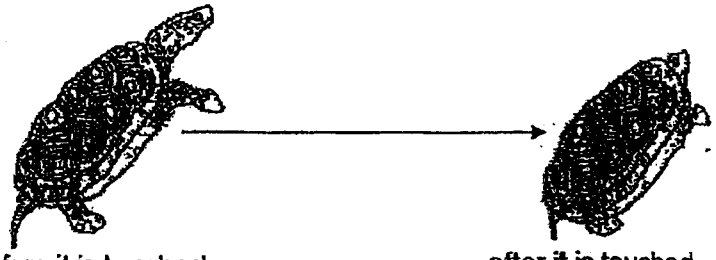

before it is touched

after it is touched

www.sgexams.com

2.

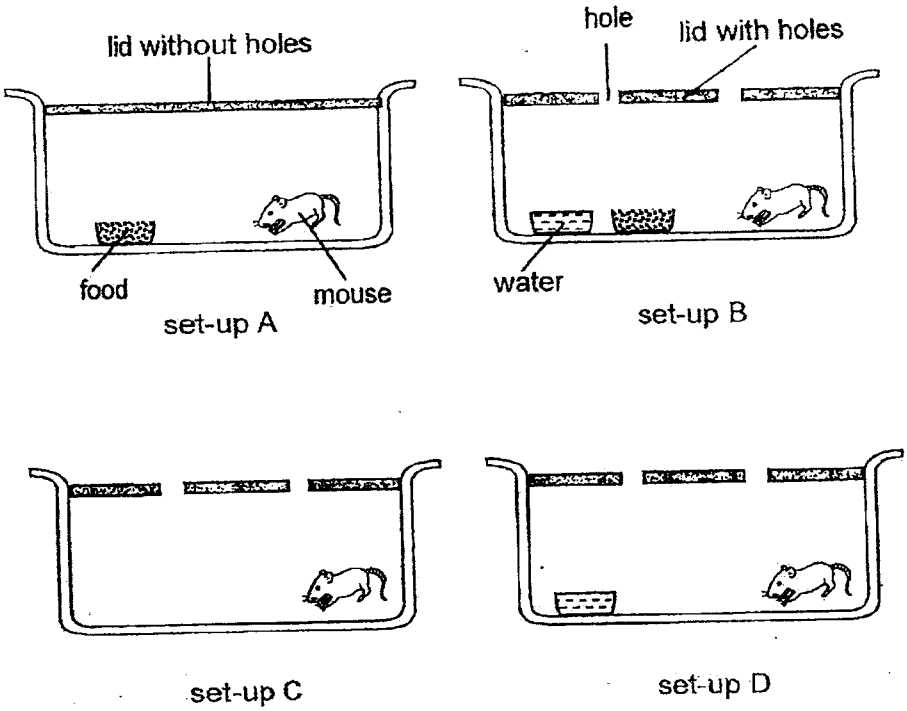

Ken conducted an experiment using four set-ups as shown below.

Which two set-ups should he use to find out if living things need food to survive?

(1) A and D

(2) B and C

(3) A and C

(4) B and D

3.

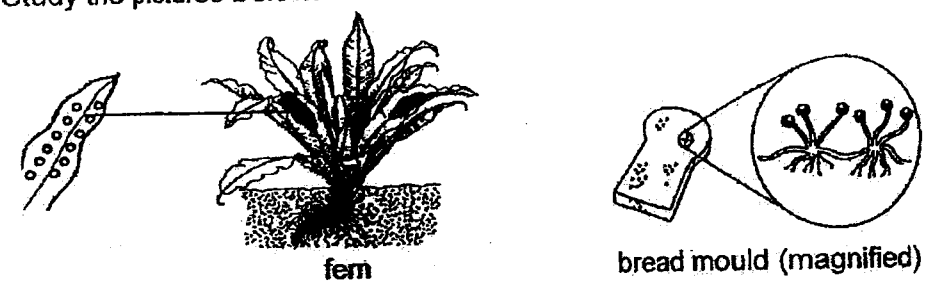

Study the pictures below.

Which statement about the bread mould and the fern is correct?

(1) Both produce flowers.

(2) Both make their own food.

(3) Both need sunlight to grow.

(4) Both reproduce from spores.

www.sgexams.com

4. Jane grouped some animals into Group E and Group F as shown below.

Group E	Group F
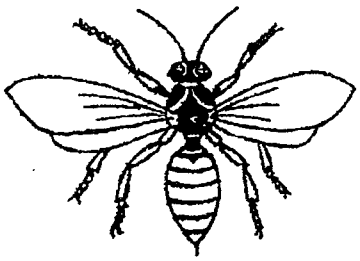	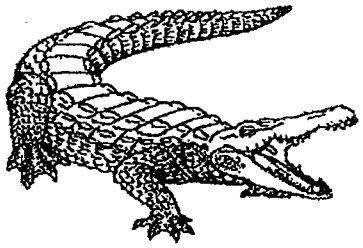
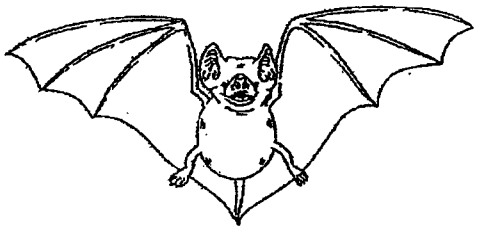	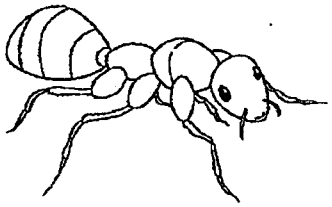
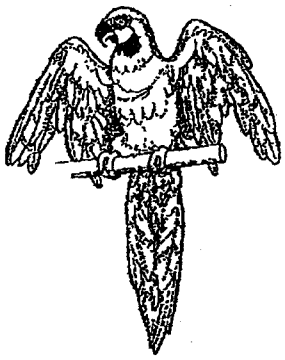	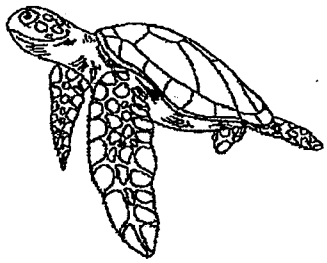

Which of the following characteristics of animals did Jane use to classify the animals?

(1) number of legs

(2) presence of tail

(3) presence of wings

(4) number of body parts

www.sgexams.com

5.

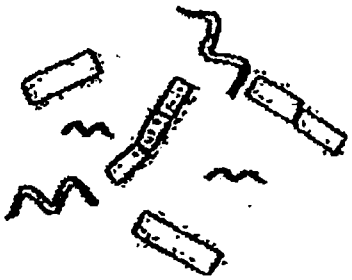

The table below shows the characteristics of four different living things, A, B, C and D. A tick (✓) means the living thing has the characteristic.

Characteristic	A	B	C	D
It makes its own food.		✓		✓
It reproduces from seeds.				✓
It responds to changes around it.	✓	✓	✓	✓
It can only be seen using a microscope.	✓			

bacteria

From the table above, which of the living things, A, B, C or D, could be bacteria?

(1) A

(2) B

(3) C

(4) D

www.sgexams.com

6.

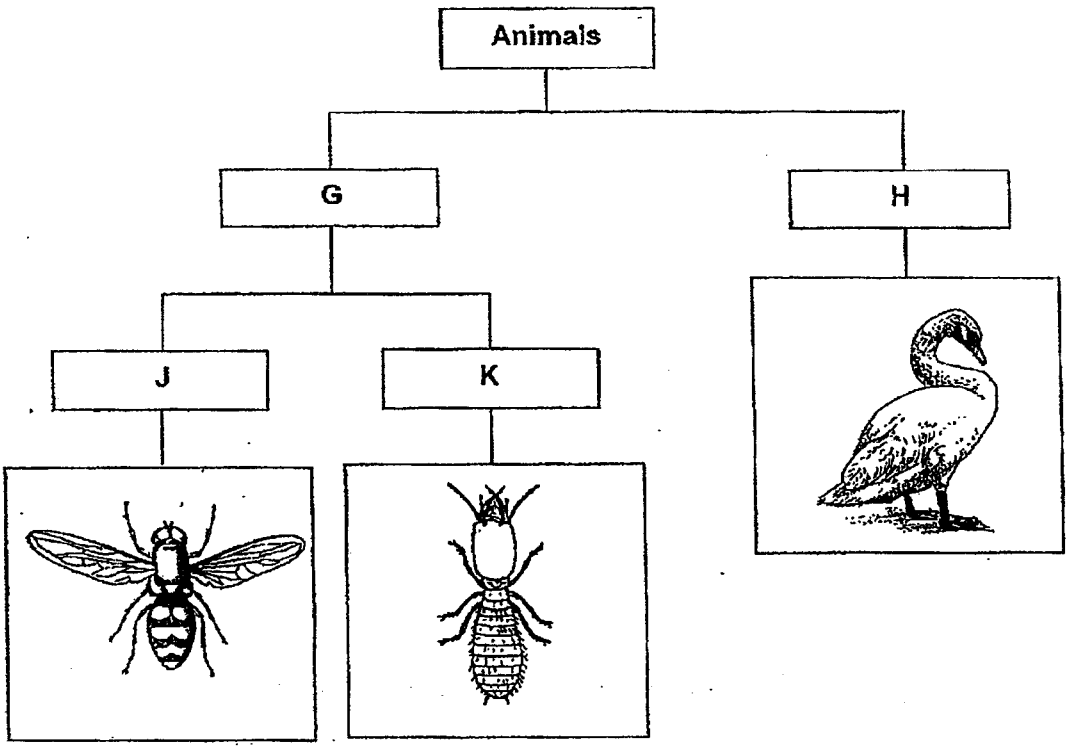

Study the classification chart below.

Which of the following are the correct headings for G, H, J and K?

	G	H	J	K
(1)	No feathers	Has feathers	Lays eggs	Does not lay eggs
(2)	Six legs	Two legs	Has wings	No wings
(3)	No beak	Has beak	Does not lay eggs	Lays eggs
(4)	Does not lay eggs	Lays eggs	Has wings	No wings

www.sgexams.com

7.

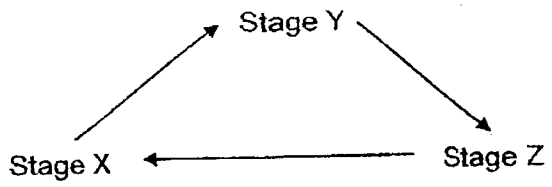

The life cycle of a flowering plant goes through stages X, Y and Z as shown in the diagram below.

If stage X is the stage of the plant's life cycle where it has no roots yet, what is the name of stage Z of the life cycle?

(1) egg

(2) seed

(3) adult plant

(4) young plant

8.

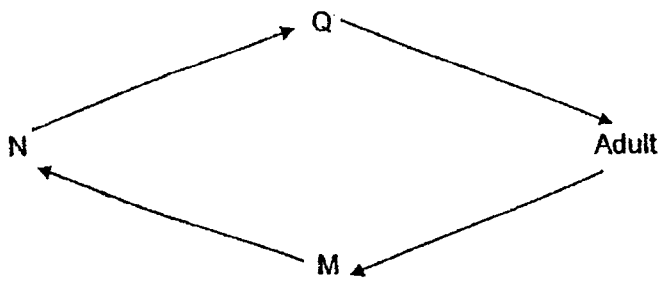

The diagram below shows the life cycle of an insect.

Which of the following shows the correct stages of its life cycle?

	M	N	Q
(1)	Egg	Pupa	Nymph
(2)	Nymph	Pupa	Egg
(3)	Egg	Larva	Pupa
(4)	Pupa	Larva	Egg

www.sgexams.com

9. Which of the animals below has a life cycle that has a different number of stages from the rest?

(1)

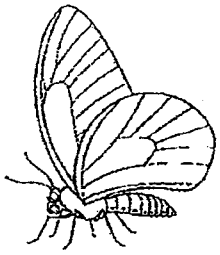

butterfly

(2)

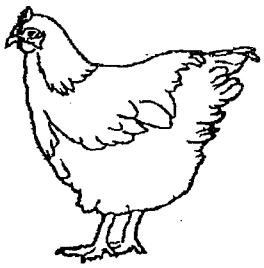

chicken

(3)

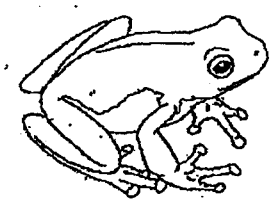

frog

(4)

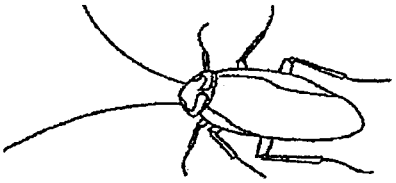

cockroach

www.sgexams.com

10. Study the life cycles of animals, R and S below.

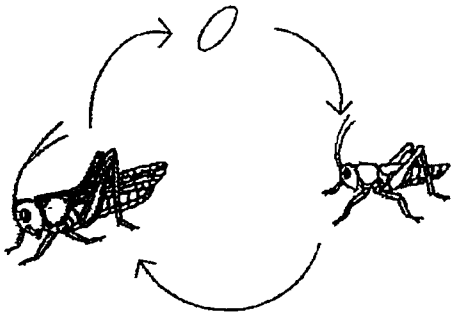

Life cycle of animal R

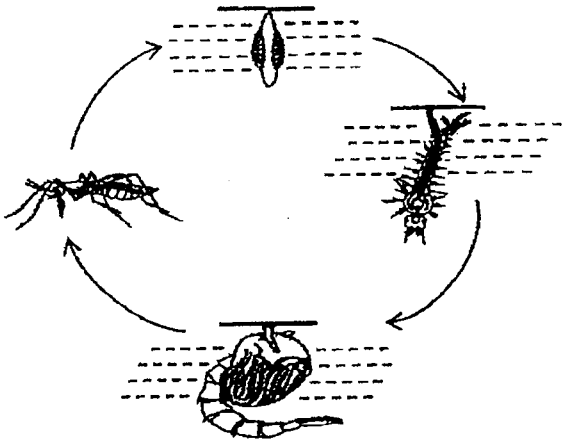

Life cycle of animal S

Which of the following is true of the life cycles shown above?

(1) The young of animals, R and S, do not feed.

(2) The young of animals, R and S, live in water.

(3) Animal S has a pupal stage while animal R does not have a pupal stage.

(4) The young of animal R does not look like the adult but the young of animal S does.

www.sgexams.com

11. Abdul observed two animals, T and U, and completed the table as shown below. A tick (✓) means the animal has the characteristic.

Observation	Animal T	Animal U
It has three body parts.		✓
Its young lives in water.	✓	
Its young looks like its adult.		✓

Based on the table above, which of the following animals would most likely represent animals, T and U?

	Animal T	Animal U
(1)	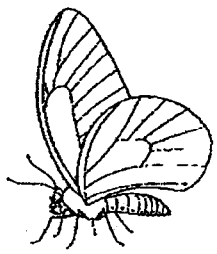	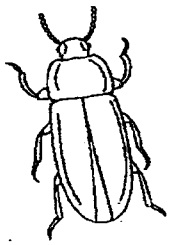
(2)	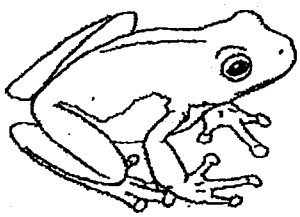	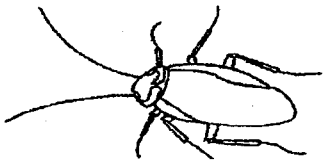
(3)	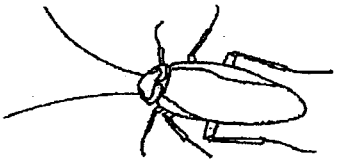	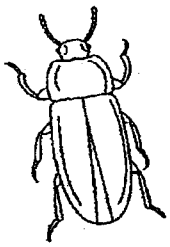
(4)	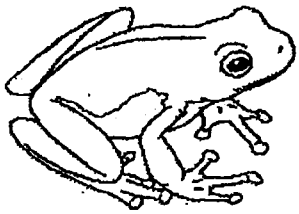	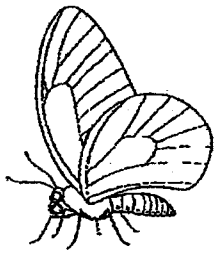

www.sgexams.com

12.

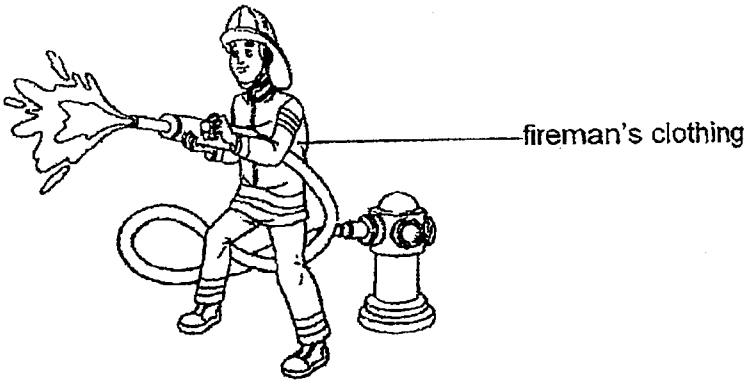

The fireman wears the clothing as shown below when he puts out fires.

Based on the properties shown below, which material, A, B, C or D, is the most suitable for making the fireman's clothing?

	Material	Property		
		flexible	waterproof	strong
(1)	A	×	×	×
(2)	B	×	✓	✓
(3)	C	✓	✓	✓
(4)	D	✓	×	✓

Key
✓ : yes
× : no

www.sgexams.com

13.

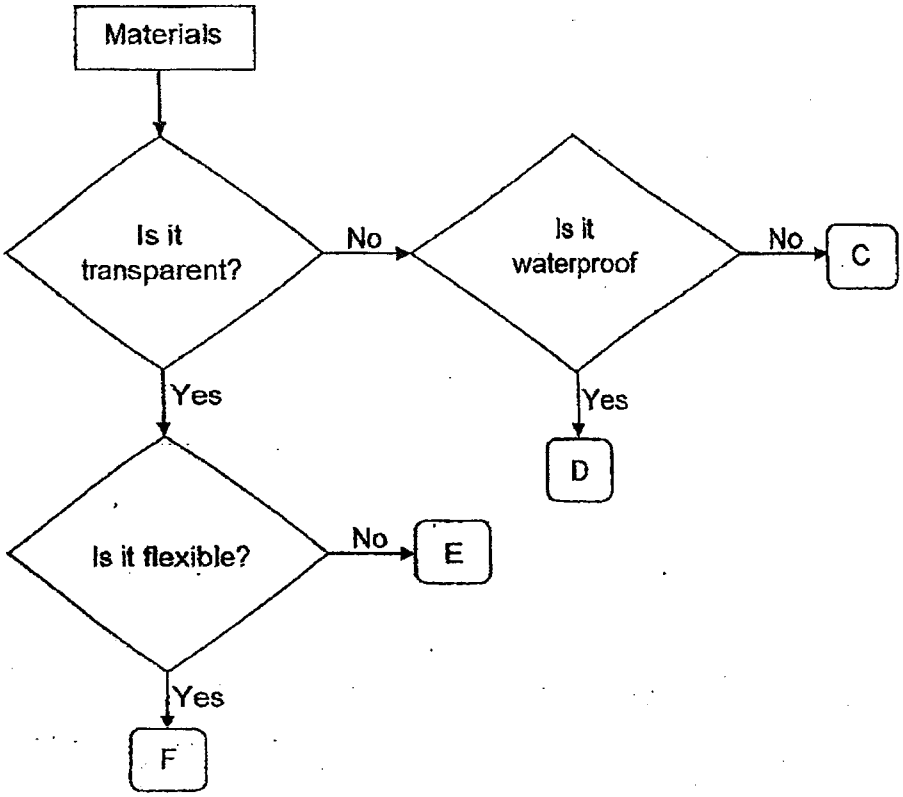

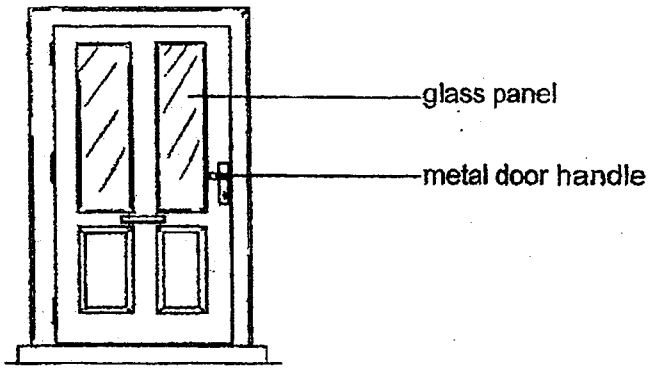

Study the flowchart below.

Based on the flowchart above, which of the following materials, C, D, E or F, is used to make the glass panel and metal door handle?

	glass panel	metal door handle
(1)	E	D
(2)	F	E
(3)	D	C
(4)	C	F

www.sgexams.com

14.

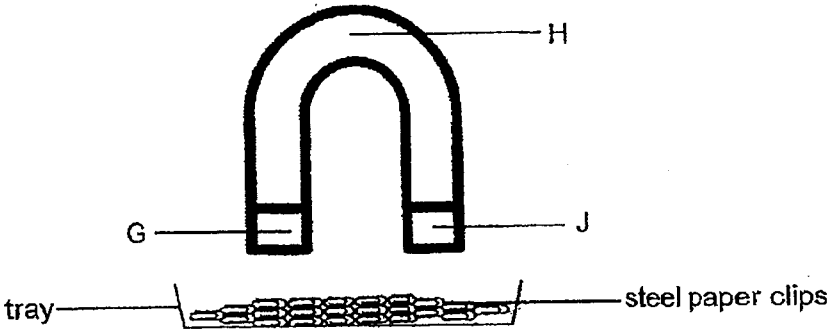

Study the U-shaped magnet shown below.

The magnet was placed in a tray of steel paper clips. Which of the following best represents the number of steel paper clips attracted to the parts, G, H and J?

	G	H	J
(1)	5	10	5
(2)	10	5	10
(3)	10	10	10
(4)	10	10	5

www.sgexams.com

15.

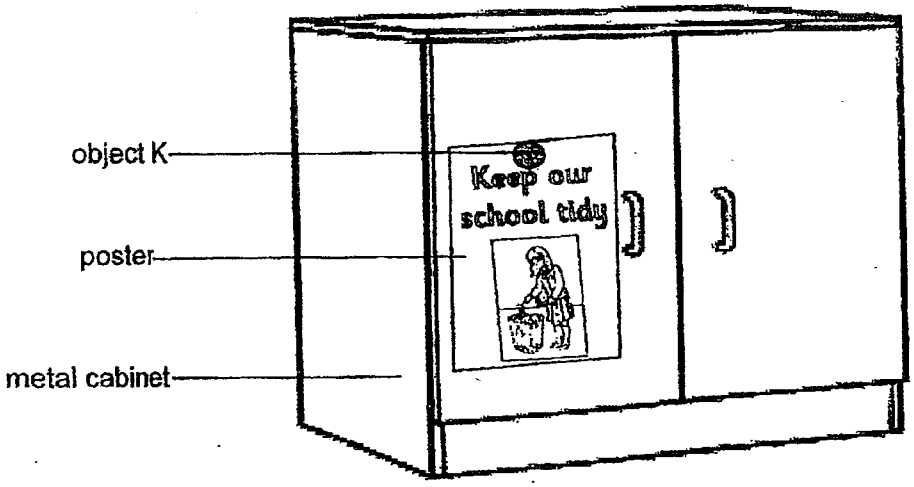

Mrs Chan displayed a poster on the metal cabinet by placing object K on top of the poster.

What can object K and the metal cabinet be made of?

	object K	metal cabinet
(1)	magnet	non-magnetic material
(2)	magnetic material	magnetic material
(3)	non-magnetic material	magnet
(4)	magnet	magnetic material

www.sgexams.com

16. Study the set-ups below.

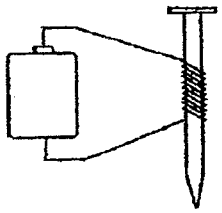

set-up P

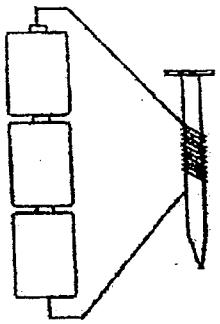

set-up Q

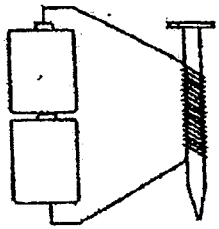

set-up R

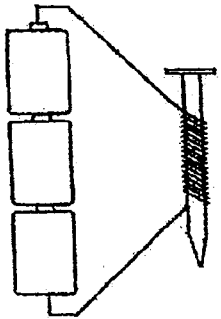

set-up S

Which of the following set-ups, P, Q, R or S, will have the greatest magnetic strength of attraction?

(1) P

(2) Q

(3) R

(4) S

www.sgexams.com

17.

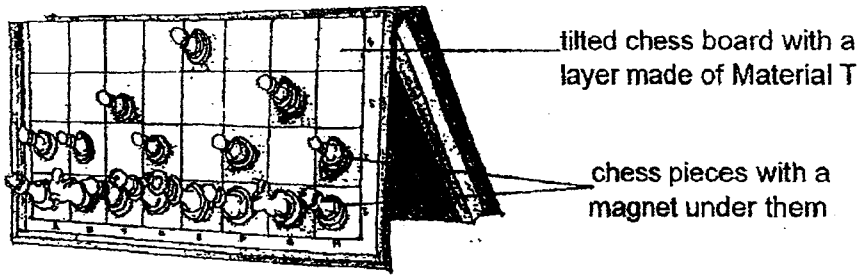

Karen made a chess set as shown below. The chess board has a layer made of Material T. She then folded it as shown and observed if the chess pieces stay on the board.

Karen tested the chess pieces again by replacing material T with materials, U, V and W, and recorded her observation in the table shown below.

Material of chess board	Can the chess pieces stay on the board when it is folded?
T	Yes
U	No
V	No
W	Yes

What could Karen infer from this observation?

(1) Materials T and V are not made of metal.

(2) Materials U and V are magnetic materials.

(3) Materials V and W are non-magnetic materials.

(4) Materials T and W can be attracted to a magnet.

End of Booklet A

www.sgexams.com

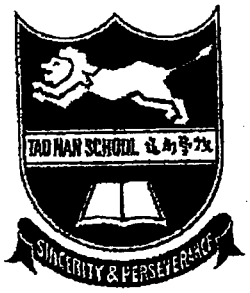

2023 PRIMARY 3 END-OF-YEAR EXAMINATION

Name : _____ ( )

Class : Primary 3 ( )

Parent's Signature : _____

Date: 26 October 2023

Time: 8.00 a.m. – 9.15 a.m.

Duration: 1 hour 15 minutes

SCIENCE

BOOKLET B

INSTRUCTIONS TO CANDIDATES

1. Write your name, class and register number.
2. Do not turn over this page until you are told to do so.
3. Follow all instructions carefully.
4. Answer all questions.
5. Write your answers in the booklet.

Booklet A	34
Booklet B	26
Total	60

www.sgexams.com

Booklet B (26 marks)
For questions 18 to 26, write your answers clearly in this booklet.

The number of marks available is shown in brackets [ ] at the end of each question or part question.

(26 marks)

18.

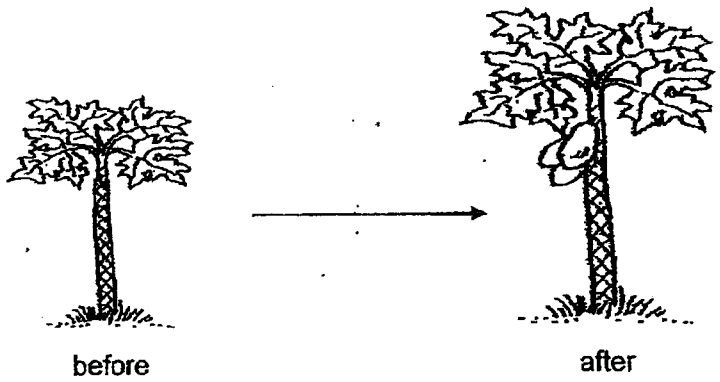

The diagram below shows plant A in the wild.

(a) Which characteristic of living things does plant A show? [1]

_____

_____

(b)

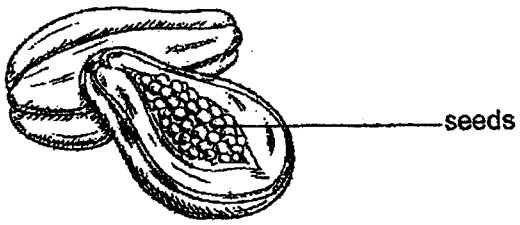

The diagram below shows the cross section of the fruit of plant A. How are the seeds important to plant A? [1]

_____

_____

(c) It did not rain for months. What would happen to plant A? Explain why. [1]

_____

_____

Score	/ 3

www.sgexams.com

19.

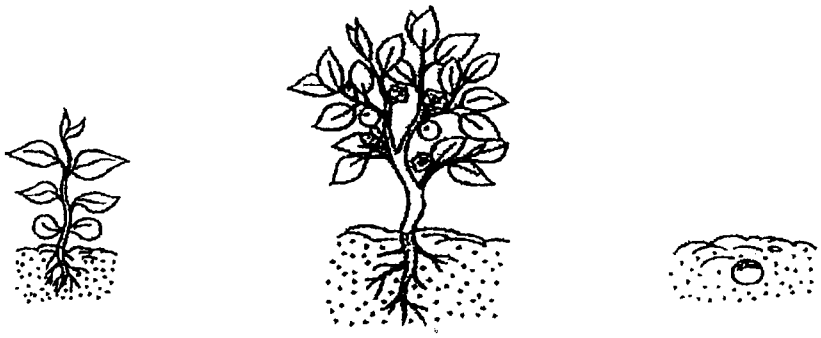

Sarah drew pictures of different stages of the life cycle of a plant. B, C and D are the different stages of the life cycle.

B C D

(a)

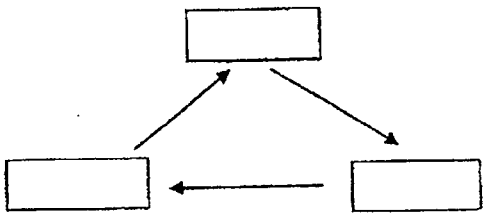

Using letters B, C and D, fill in the boxes to complete the life cycle of the plant. [1]

(b) State one difference of a plant part that is shown in both stages B and C. [1]

_____

_____

(c) Based on the pictures shown above, can you conclude this is a flowering plant? Explain why. [1]

_____

_____

Score	/ 3

www.sgexams.com

20.

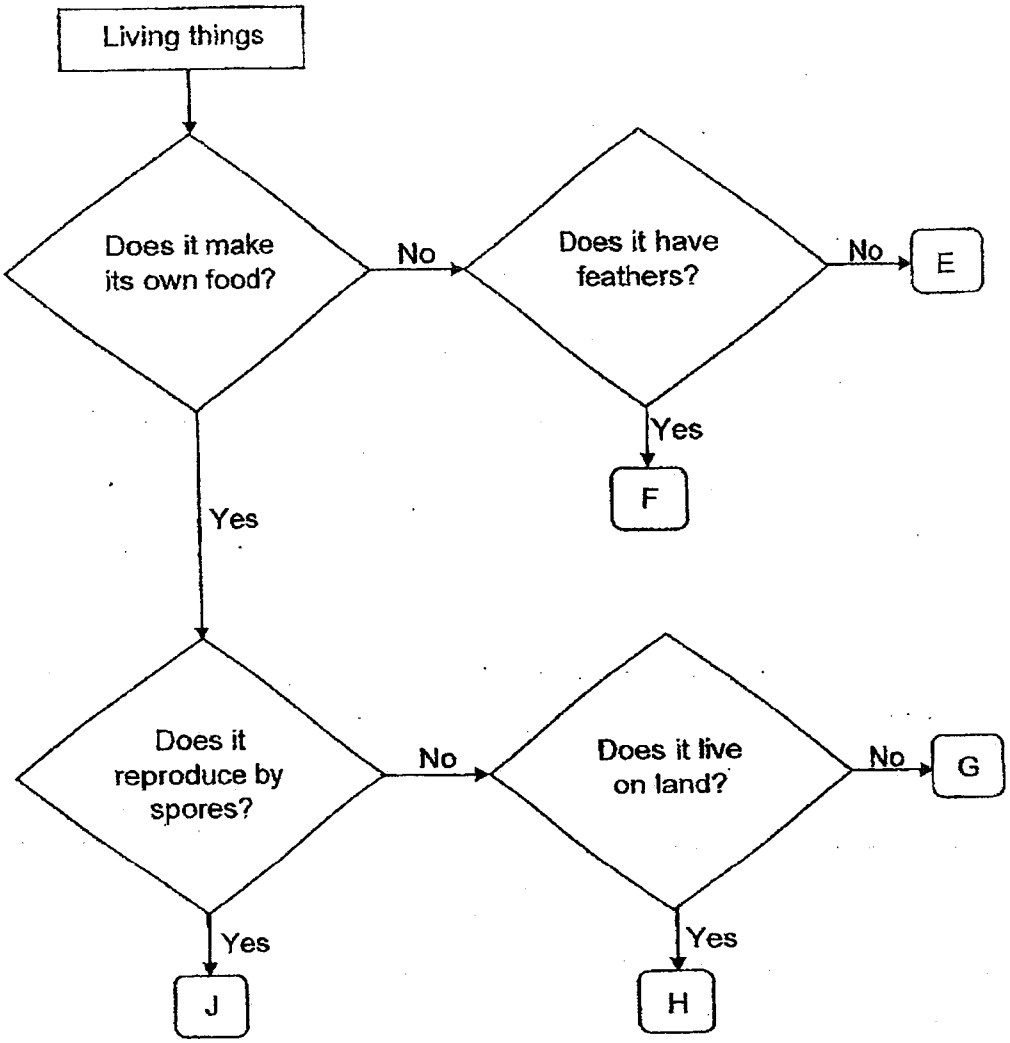

Study the flowchart below.

(a) Based on the flowchart, state the difference between living things, H and J. [1]

_____

_____

Score	/ 1

www.sgexams.com

(b) Based on the flowchart, write the letters, E, F, G, H or J, that represent the living things shown in the pictures below. [1]

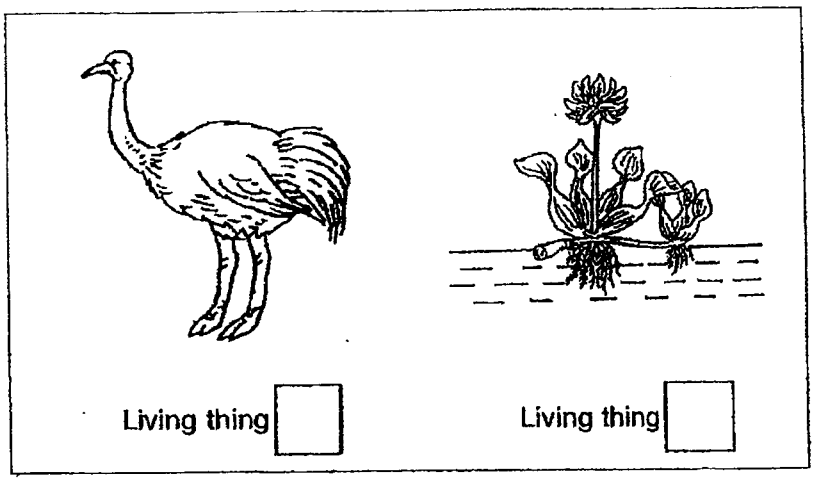

The diagram below shows plant K.

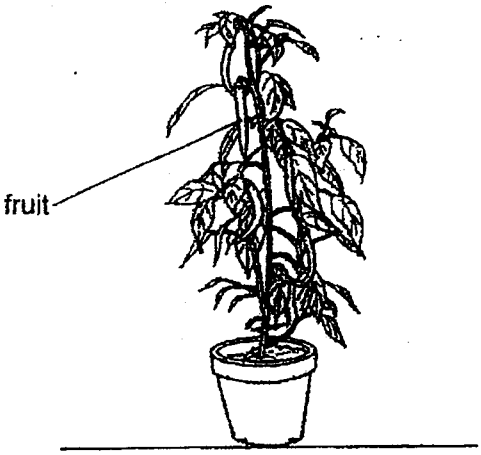

(c) Based on the flowchart, can 'G' be plant K? Explain why. [1]

_____

_____

Score	/ 2

www.sgexams.com

21.

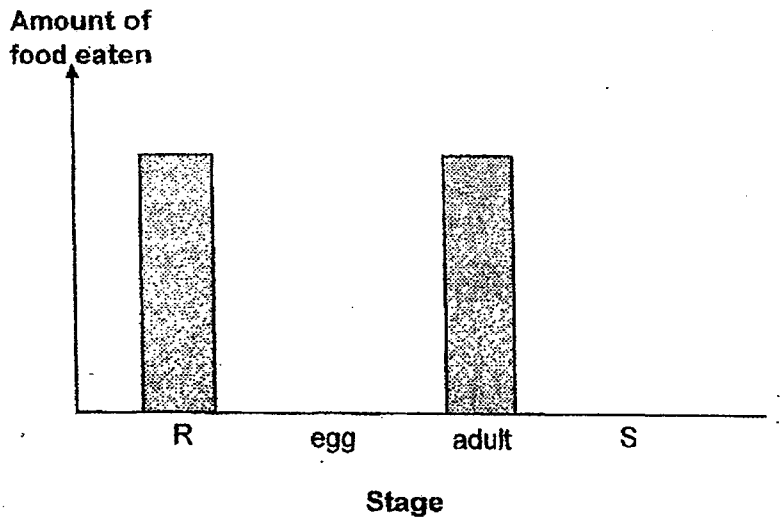

Kumar conducted an experiment on mealworm beetles. He recorded the amount of food eaten in each stage of its life cycle in the graph below. R, S, egg and adult are the different stages in its life cycle.

(a) Based the information from the graph, at which stage, R or S, is the mealworm beetle a larva? Explain why. [1]

_____

_____

(b)

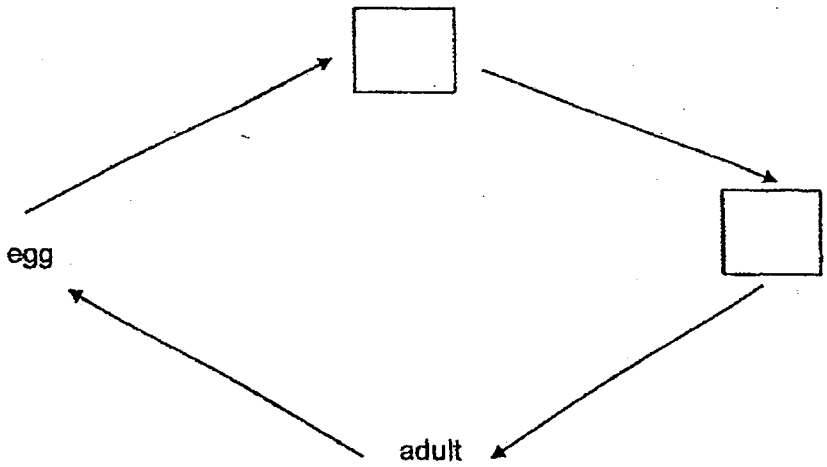

Based on the graph above, fill in the boxes below with the letters, R or S, to complete the life cycle of the mealworm beetle. [1]

Score	/ 2

www.sgexams.com

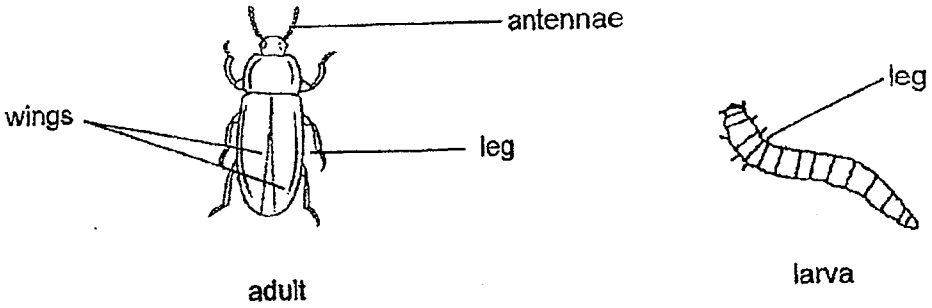

Mealworm beetles are pests as they feed on plants. The diagrams below show a mealworm beetle and its larva.

(c) Using a characteristic from the diagrams above, explain why it is more difficult to get rid of the adult than the larva? [1]

_____

_____

Score	/ 1

www.sgexams.com

22.

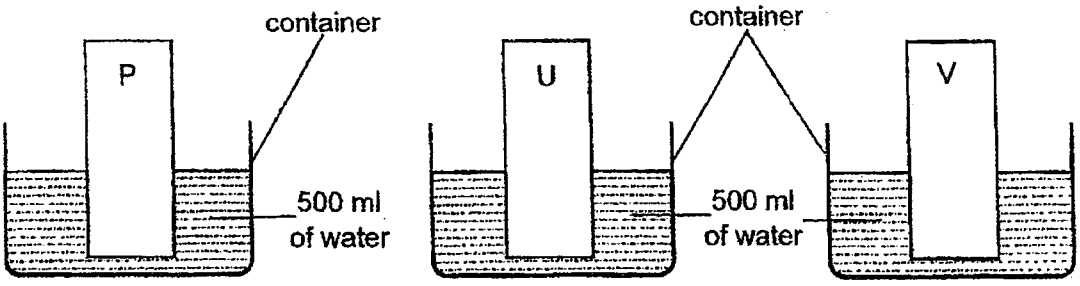

Alvin placed three different materials, P, U and V, into three identical containers containing 500 ml of water each. The materials are of the same shape, size, and thickness, as shown in the diagrams below.

After five minutes, he removed the three materials. The table below shows the amount of water left in the containers.

Material	Amount of water left in the container (ml)
P	200
U	0
V	500

(a) Arrange the three materials, P, U and V, in order of its ability to absorb water. [1]

does not absorb water at all ⟶ absorbs the most water

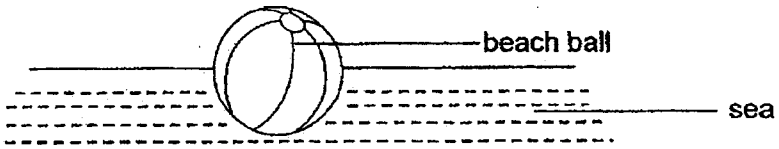

The diagram below shows a beach ball.

(b) Apart from being waterproof, what other property must a beach ball have as shown above? [1]

_____

_____

Score	/ 2

www.sgexams.com

23.

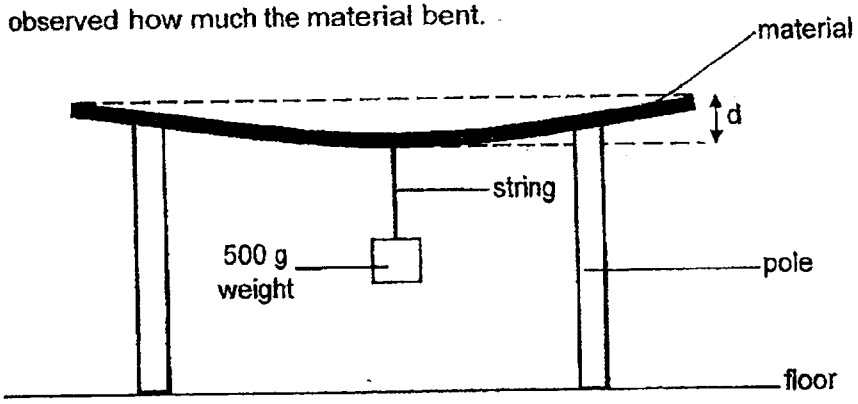

Celine wanted to compare the flexibility of three different materials of same size and length, W, X and Y. She hung a 500 g weight on each sheet of material using an identical string and observed how much the material bent.

She then measured the distance, d, shown above and recorded the results in the table below.

Material	Distance, d (cm)		
	First Try	Second Try	Third Try
W	1	1	1
X	10	8	12
Y	7	5	6

(a) Based on Celine's experiment, which material, W, X or Y, is the most flexible? Explain your answer. [1]

_____

_____

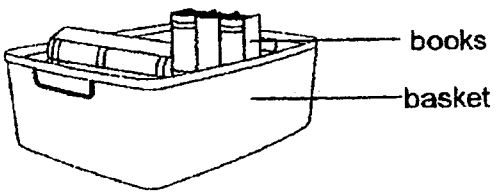

The diagram below shows a basket with some books.

(b) Based on Celine's experiment, which material, W, X or Y, is the most suitable for making the basket? Explain your answer. [1]

_____

_____

Score	/ 2

www.sgexams.com

24.

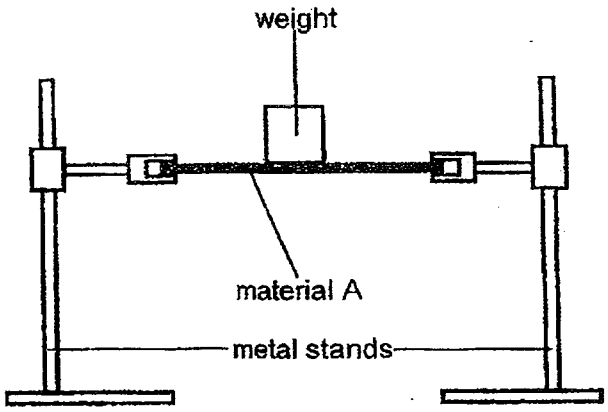

Dan set up an experiment as shown below.

Weights of different mass were placed on material A until the material broke. The experiment was then repeated with different materials, B and C. The results were shown in the table below.

Material	Mass needed for the material to break (kg)
A	10
B	35
C	50

(a) What property of material was Dan trying to test? [1]

_____

(b) Tick (✓) the variable(s) that must be kept the same to make the experiment a fair test. [1]

Variable	Variable(s) that must be kept the same
type of material	
length of material	
thickness of material	

Score	/ 2

www.sgexams.com

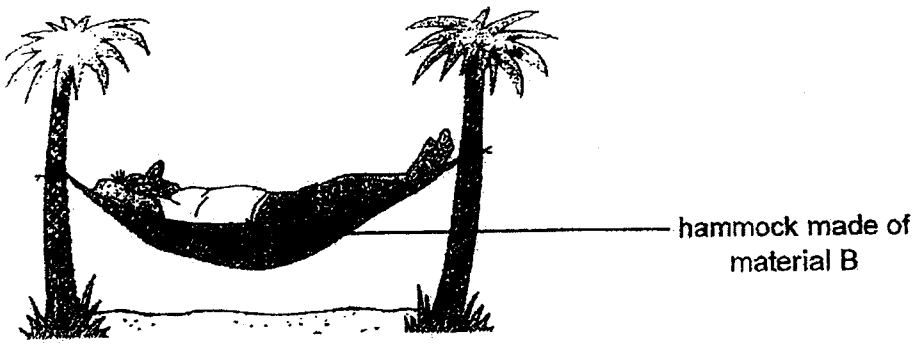

Dan wants to make a hammock using material B so that he can sleep on it as shown below.

(c) Dan's mass is 37 kg. Would it be safe for him to sleep on the hammock? Explain why. [2]

_____

_____

Score	/ 2

www.sgexams.com

25. Siti makes four magnets, K, L, M and N, using the stroking method.

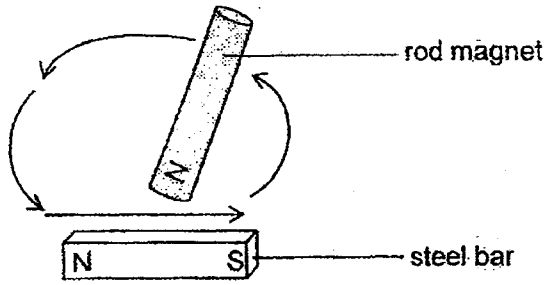

She used these magnets to attract some iron pins as shown below.

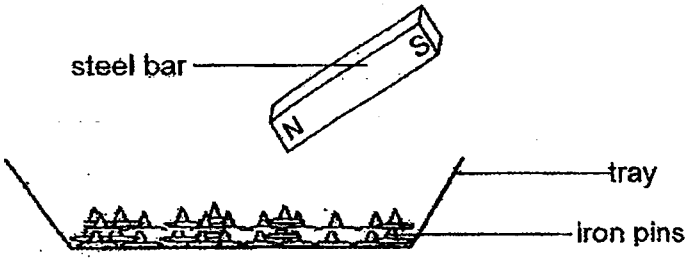

She recorded her observations in the table below.

Bars	Number of strokes	Number of iron pins attracted
K	20	2
L	30	6
M	40	Y
N	50	14

(a) Based on the results above, what is the likely value of Y? [1]

_____

(b) What can Siti conclude about the relationship between the number of strokes and the magnetic strength of the steel bar? [1]

_____

_____

Score	/ 2

www.sgexams.com

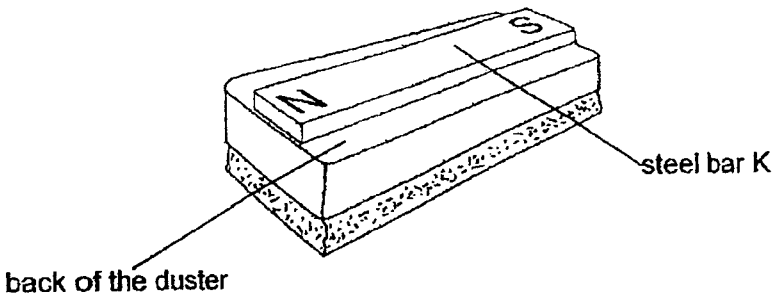

Siti attached the steel bar K on the duster as shown below. When the duster was placed on the whiteboard, it kept sliding down.

(c) Which bar, L, M or N, should she replace so that the duster will least likely slide down the whiteboard? Explain why. [1]

_____

_____

Score	/ 1

www.sgexams.com

26.

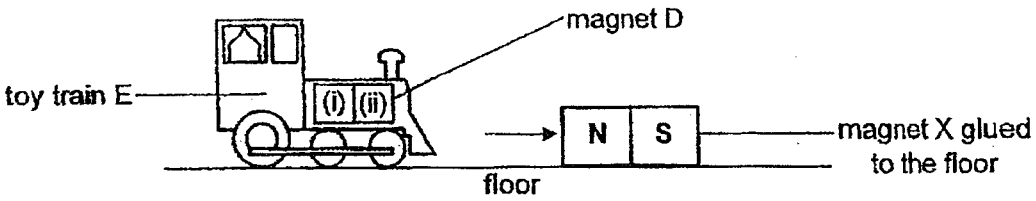

The diagram below shows a toy train E being pulled towards magnet X quickly after it is released a distance away from magnet X.

(a) Fill in the blanks, (i) and (ii), with 'N' and 'S' to represent the poles of magnet D. [1]

(i) : _____ (ii): _____

(b) Explain why toy train E is pulled towards magnet X. [1]

_____

_____

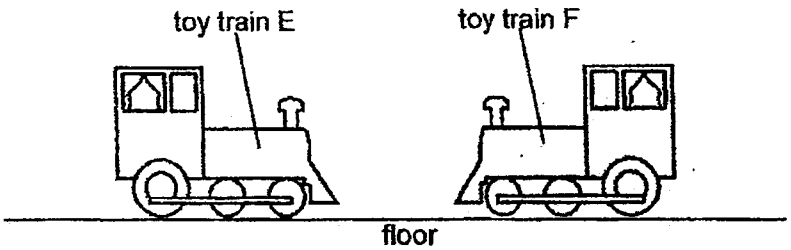

Kim Yong brought toy train E close to toy train F as shown below. Toy train F did not move at all.

(c) Explain why toy train F did not move at all. [1]

_____

_____

Score	/ 3

End of Booklet B

www.sgexams.com

www.sgexams.com

SCHOOL : TAONAN PRIMARY SCHOOL
LEVEL : PRIMARY 3
SUBJECT : SCIENCE
TERM : 2023 SA2

CONTACT :

BOOKLET A

Q1	Q2	Q3	Q4	Q5	Q6	Q7	Q8	Q9	Q10
4	4	4	3	1	2	3	3	1	3
Q 11	Q12	Q13	Q14	Q15	Q16	Q17			
2	3	1	2	4	4	4			

SECTION B

Q18)	(a) Living things can grow (b) The seeds help Plant A to reproduce/grow into plants or Seeds help Plant A to continue its own kind to live on Earth. (c) Plant A died as it did not have enough water to survive
Q19)	(a) 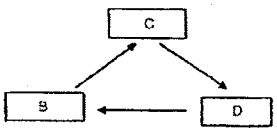 (b) The plant in stage C has flowers/fruits but the plant in stage B does not Or The Plant in stage C has longer/deeper roots than the plant in stage B Or The plant in stage C has longer/thicker/taller stem than the plant in stage B (c) Yes. It has fruits/seeds/flowers
Q20)	(a) J reproduces by spores but H does not.

www.sgexams.com

(b)

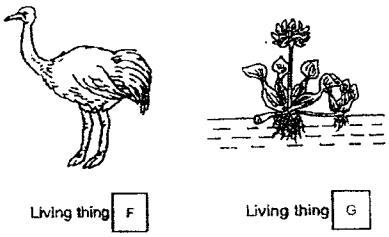

(c) No. Plant K grows on land but G does not

Q21)

(a) Stage R. Larva eats a lot and there is food eaten at stage R but not at stage S

(b)

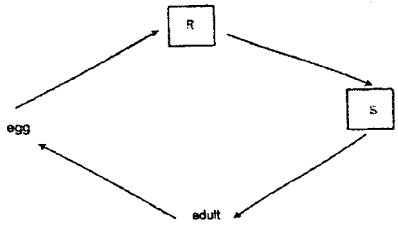

(c) The adult has wings while the larva does not have wings so the adult can fly or

The adult can crawl/move faster than the larva as it has longer legs.

Q22)

(a)

V	P	U

does not absorb water at all → absorbs the most water

(b) The beach ball floats on water/ has the ability to float.

Q23)

(a) X. X bends the most. D is the largest when hanging the same amount of weight on it.

(b) W. W is the least flexible so the basket with books will bend the least Or hold the books properly.

Q24)

(a) strength or How strong the material is

(b)

Variable	Variable(s) that must be kept the same
type of material	
length of material	✓
thickness of material	✓

www.sgexams.com

	(c) No. Material B can only hold up to 35 kg but Dan is more than 35 kg. So the hammock will break when he sleeps on it OR injure himself Or he will fall.
Q25)	(a) Any number from 7 to 13 (b) The more the number of strokes, the stronger the magnetic strength of the steel bar. (c) Steel Bar N. It is able to attract the most iron pins. Or It has the strongest/highest magnetic strength.
Q26)	(a) (i) N (ii) S (b) Unlike poles of magnets D and X are facing each other. So they are attracted to each other. (c) Toy train F is made of a non-magnetic material. So it is not attracted/repelled (by toy train E) OR Toy train F has no magnet inside. So it is not attracted/repelled by Toy train E.

www.sgexams.com

www.sgexams.com